A Cloudy Lesson

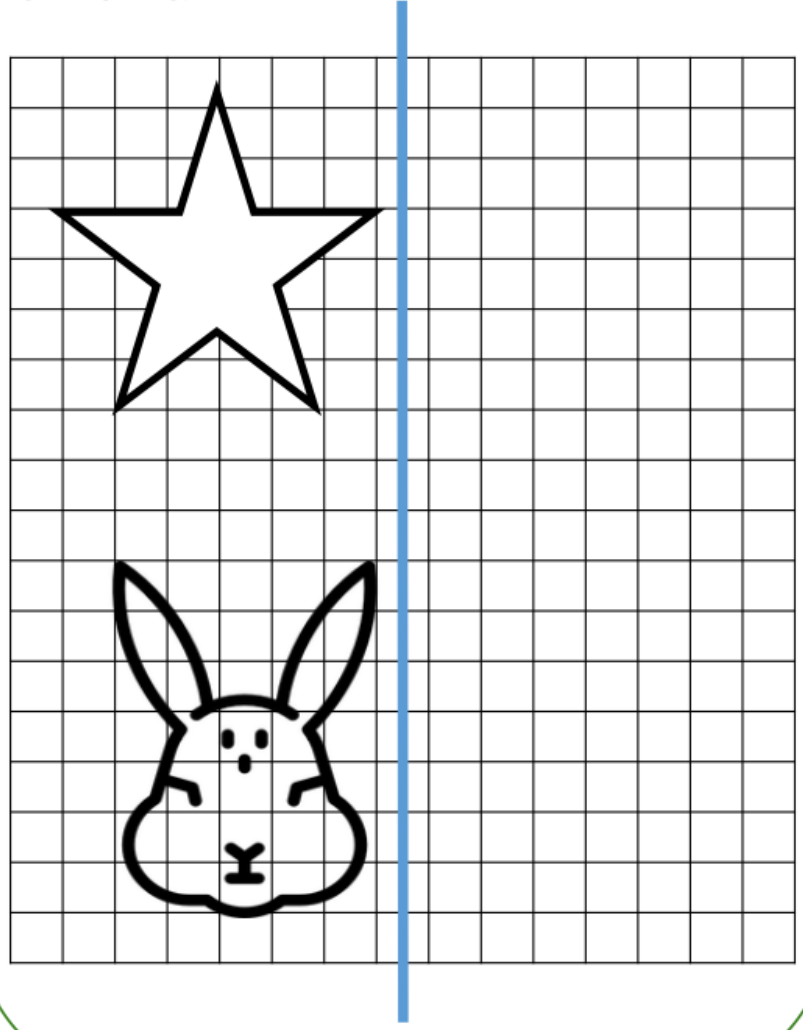

Shape Reflection: Can you reflect the cloud shapes across the mirror line?

A Cloudy Lesson

Answer Page

Cloud Addition Puzzles

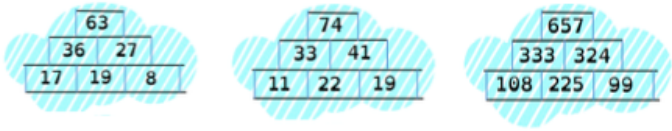

Grid Problem Solving

1) 10
2) 72
3) 2
4) 117
5) 27
6) 50
7) any
8) any

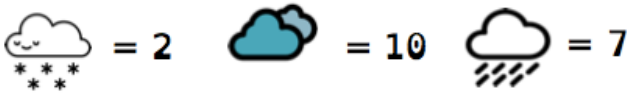

Shape Reflection

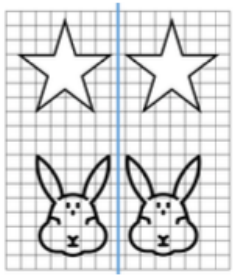