Match the Shape (2D)

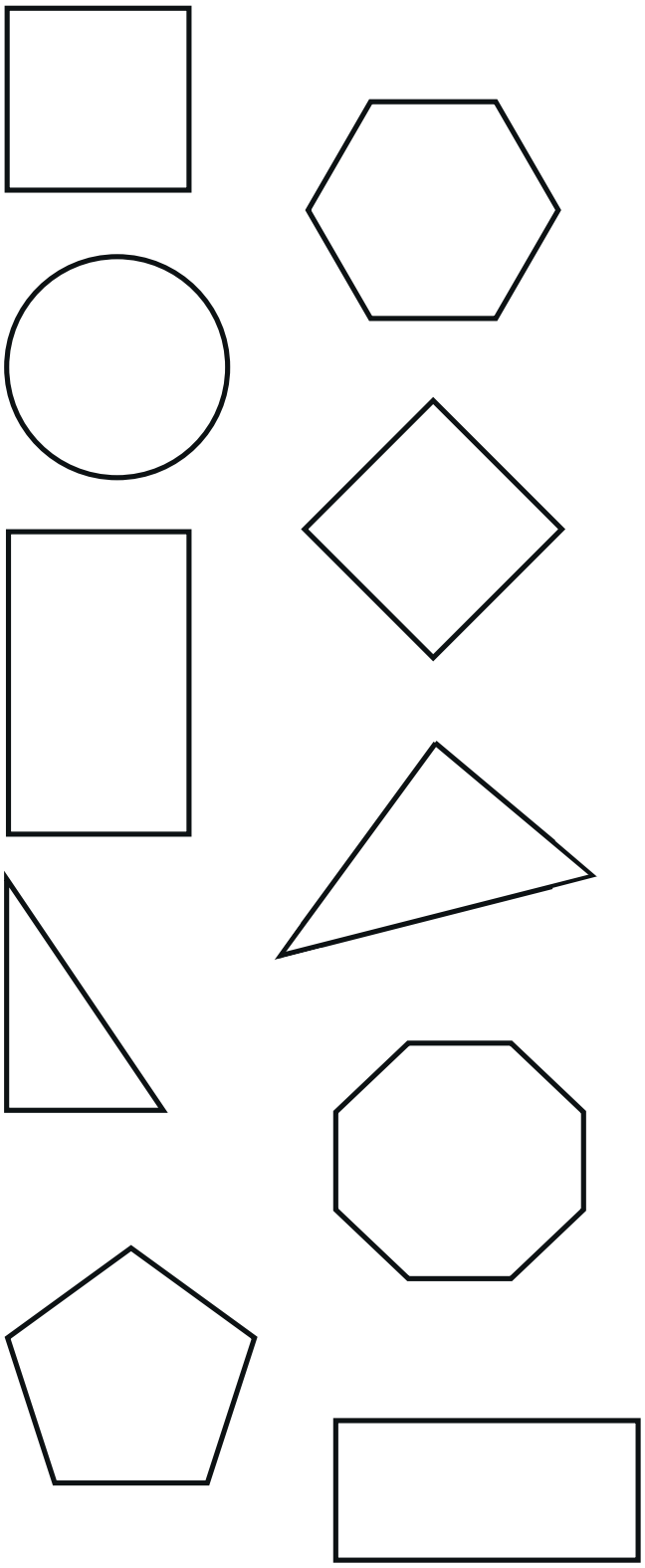

Can you match the shapes to the names?
Take care – there may be more than one of each shape!

square
triangle
pentagon
octagon
circle
rectangle
hexagon

twinkl.co.uk

Challenge: Can you tell somebody how many sides each shape has? Can you count the number of corners?

Find the Triangles

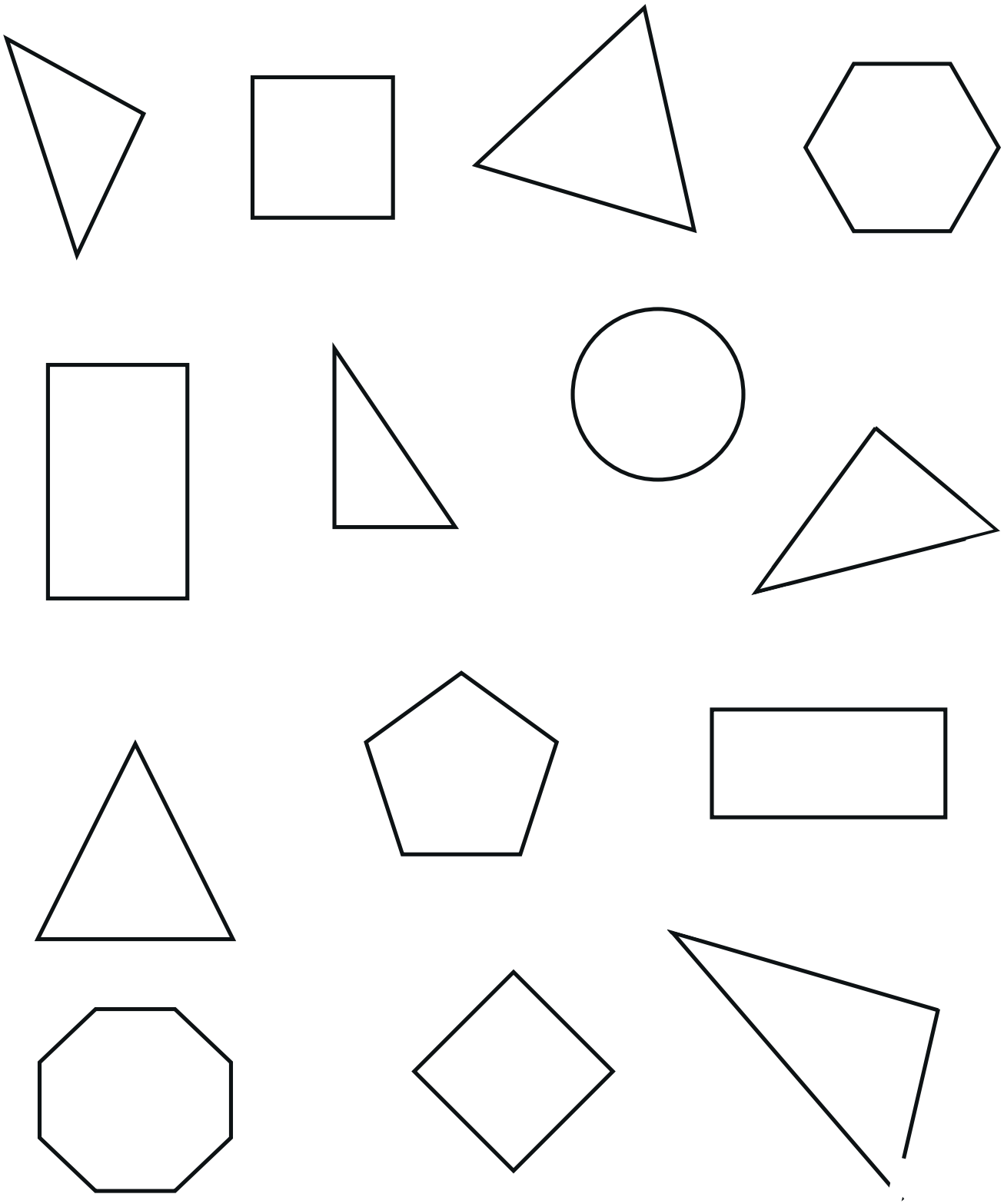

Colour all the triangles red.

twinkl.co.uk

Match the Shape (3D)

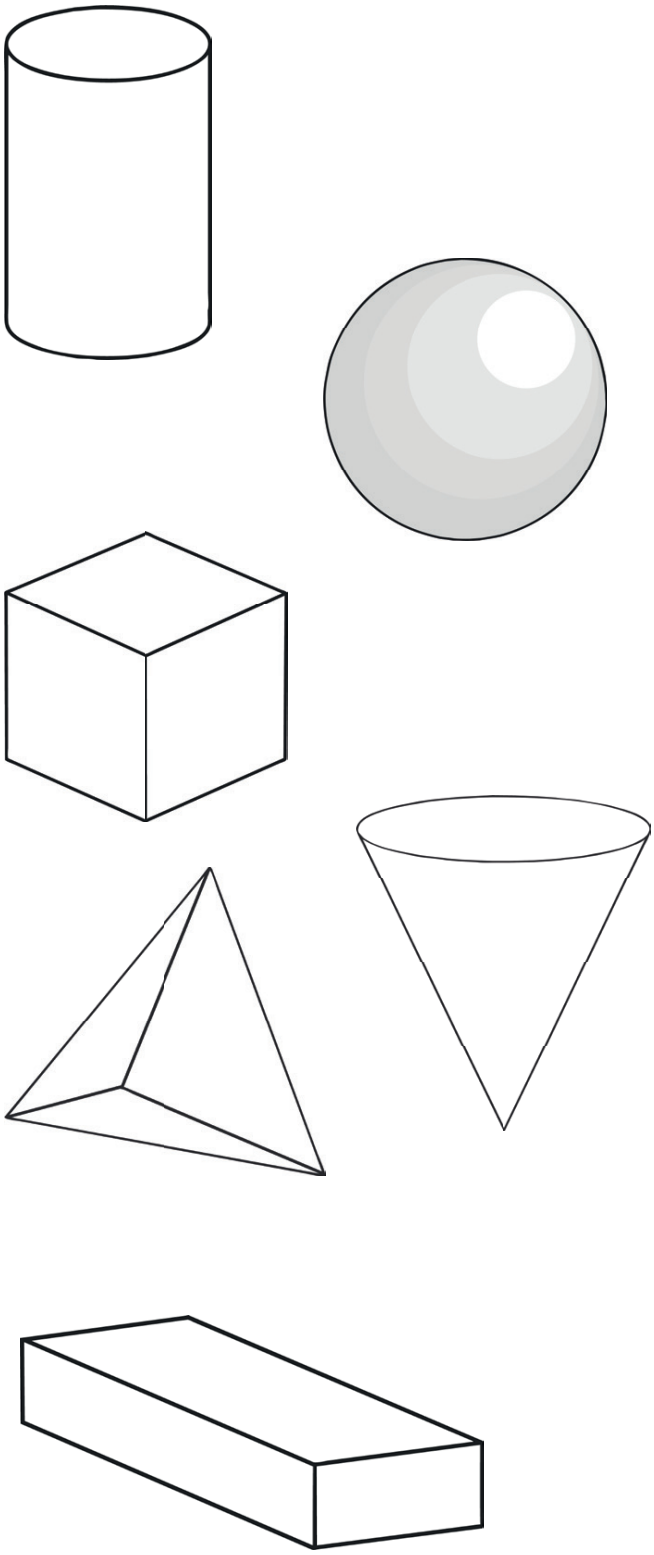

Can you match the shapes to the names?
Take care – there may be more than one of each shape!

cylinder
cuboid
sphere
cube
pyramid
cone

twinkl.co.uk

Challenge: Which shapes have a curved surface? Can you tell your helper how many faces each shape has?

Shape Hunt

Write the name of objects in your house which are these shapes.
You can draw the objects too.

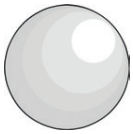 sphere	
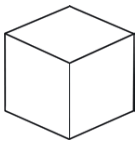 cube	
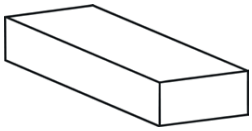 cuboid	
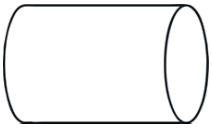 cylinder	
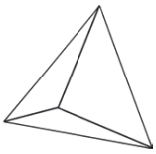 pyramid	
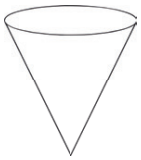 cone	

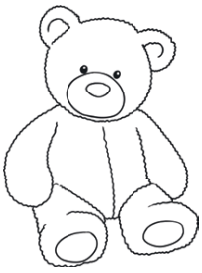

Where is Teddy?

Follow the instructions to draw a teddy bear in the right place in each picture.

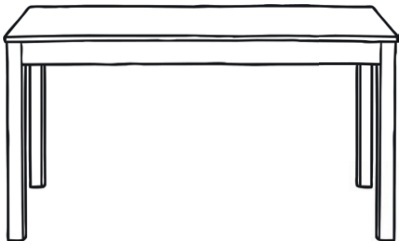

on top of the table

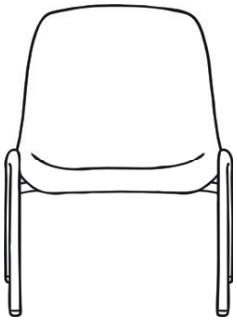

underneath the chair

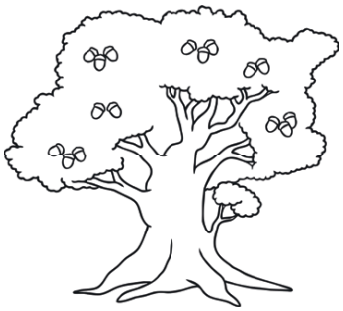

behind the tree

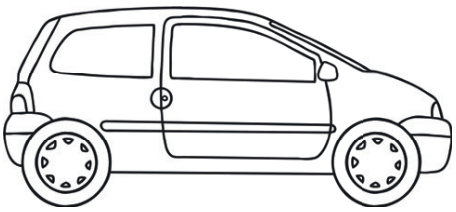

in front of the car

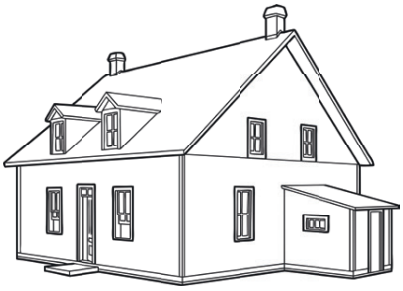

next to the house

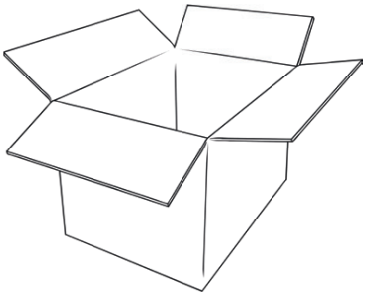

inside the box

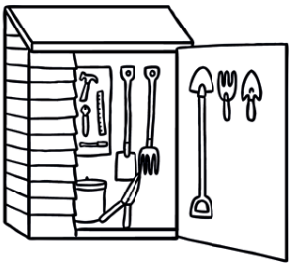

outside the shed

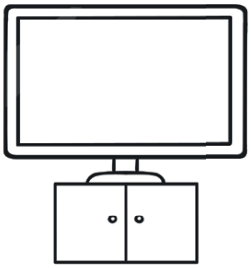

above the TV