Telling the Time in Roman Numerals

I can tell the time using a clock with Roman numerals.

1) Write the time shown underneath each clock.

a)

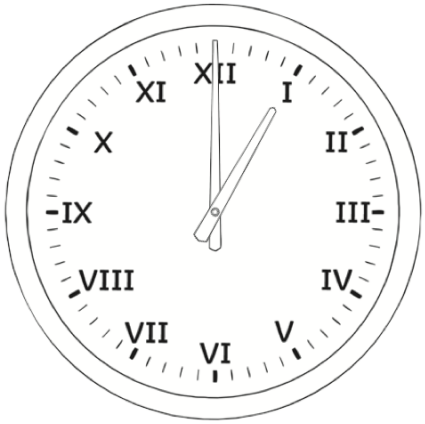

b)

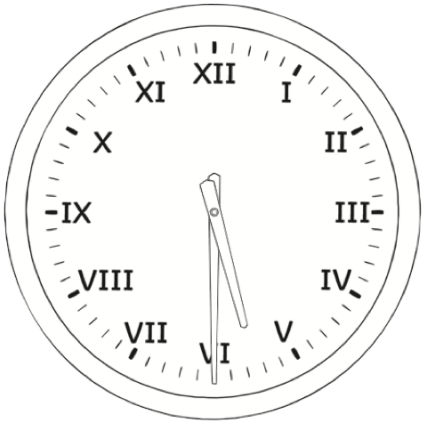

c)

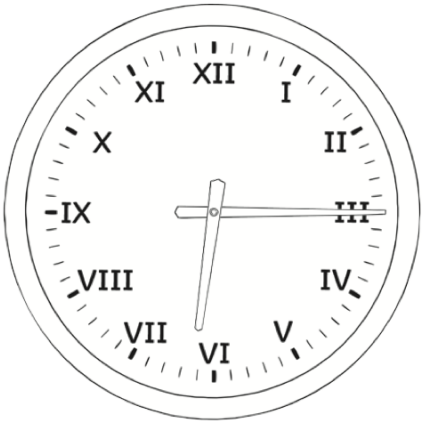

d)

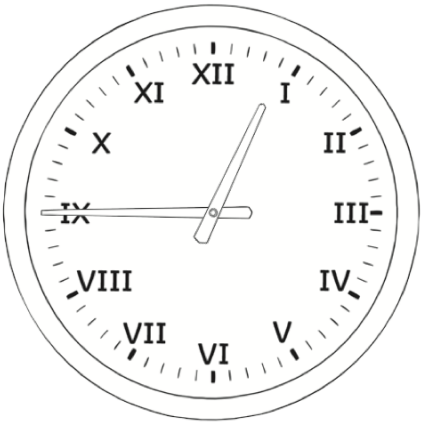

e)

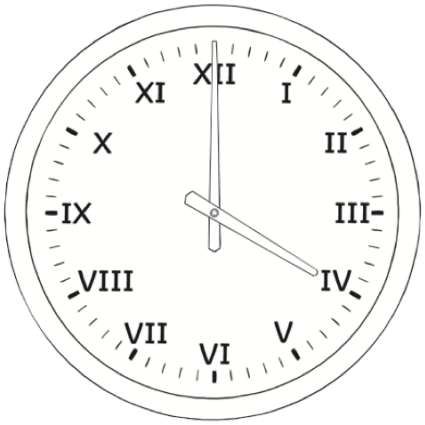

f)

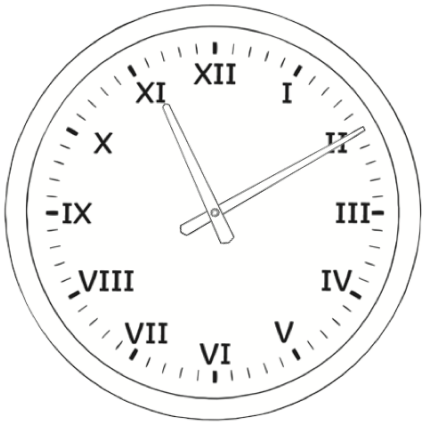

g)

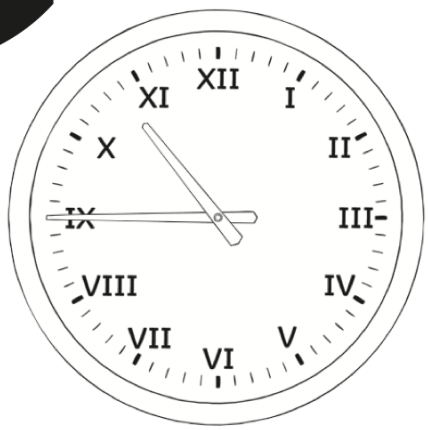

h)

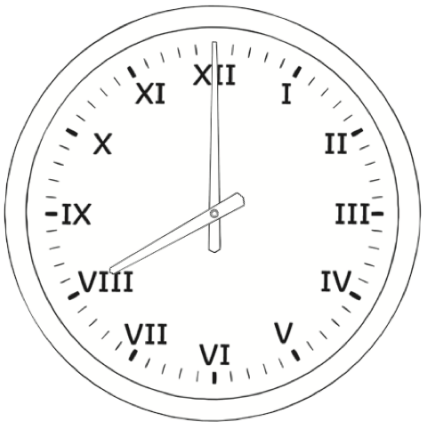

i)

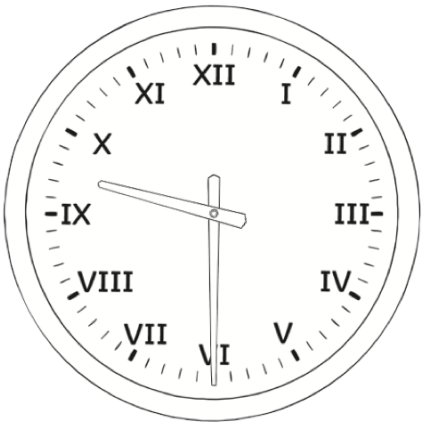

2) Use a ruler to draw hands on the clock faces to show these times:

a)

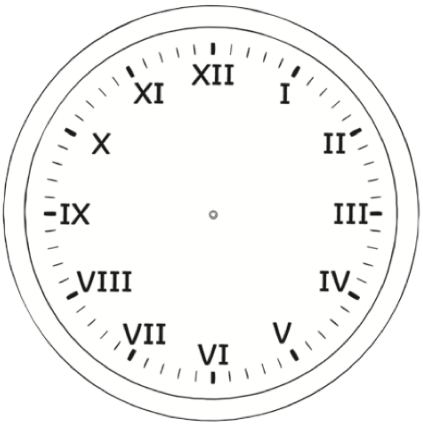

9 o'clock

b)

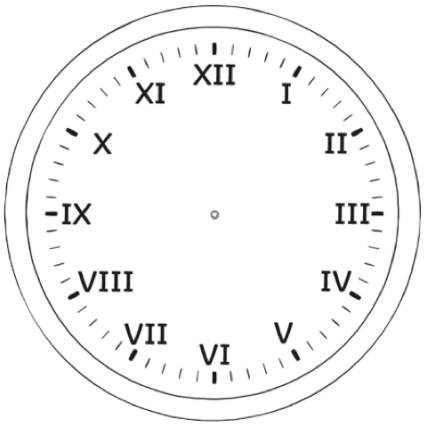

half past 7

c)

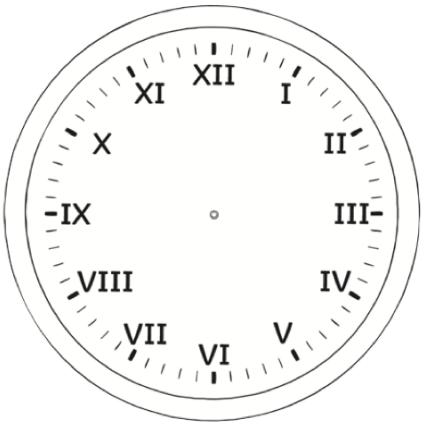

quarter past 9

d)

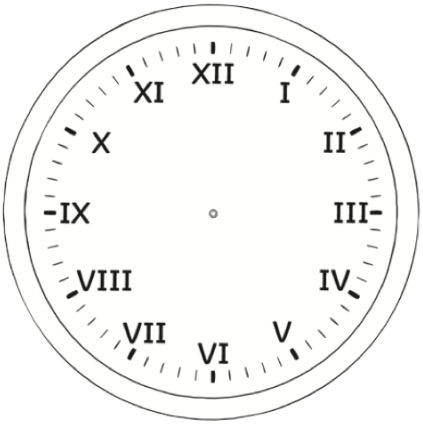

quarter to 9

e)

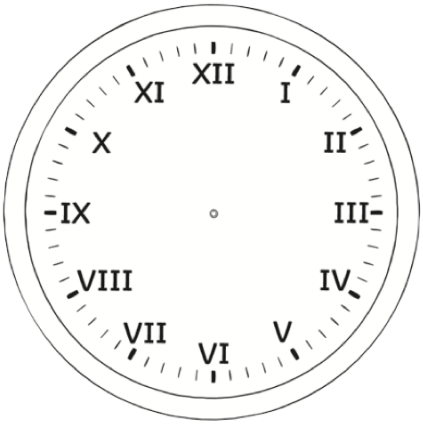

7 o'clock

f)

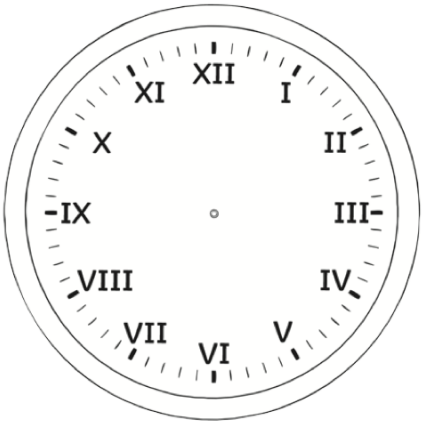

20 past 4

g)

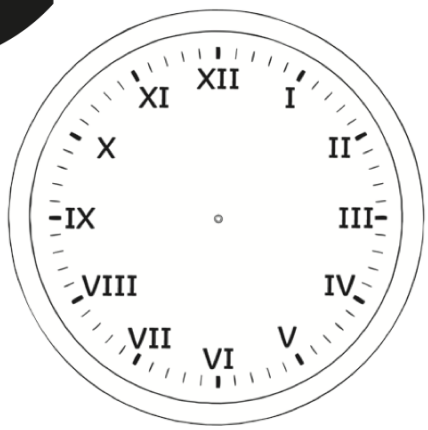

20 to 8

h)

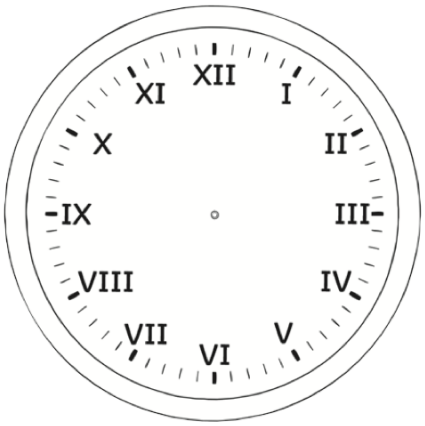

10 past 11

i)

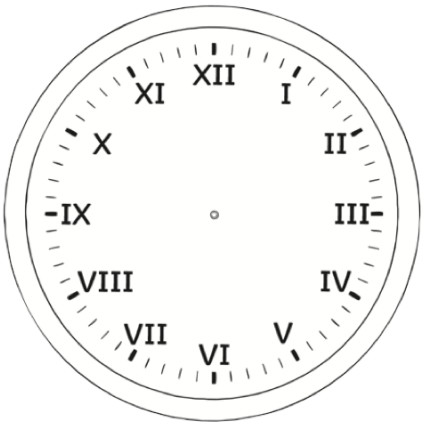

10 to 3

3) Use a ruler to draw hands on the clock faces and write the times underneath to answer the questions.

a)

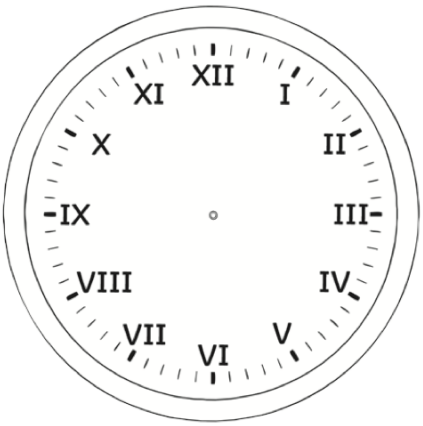

It is quarter past 6. My friend is coming to my house in 20 minutes. What time will he be here?

b)

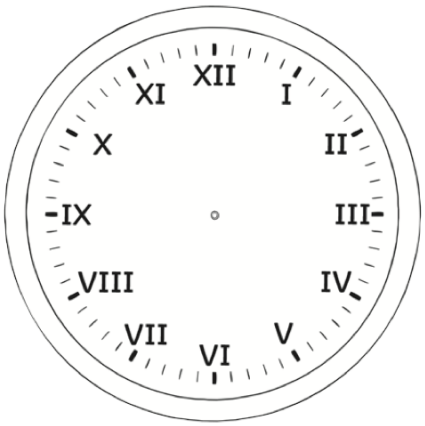

My favourite TV show lasts 15 minutes. If it starts at 10 past 4, what time will it end?

c)

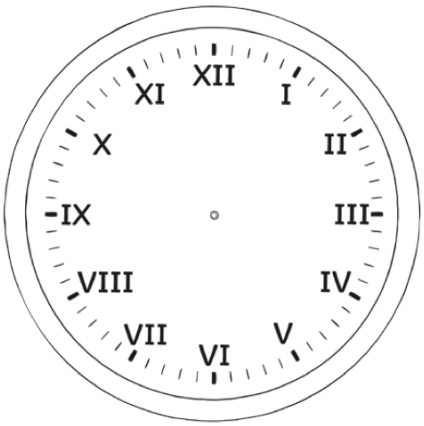

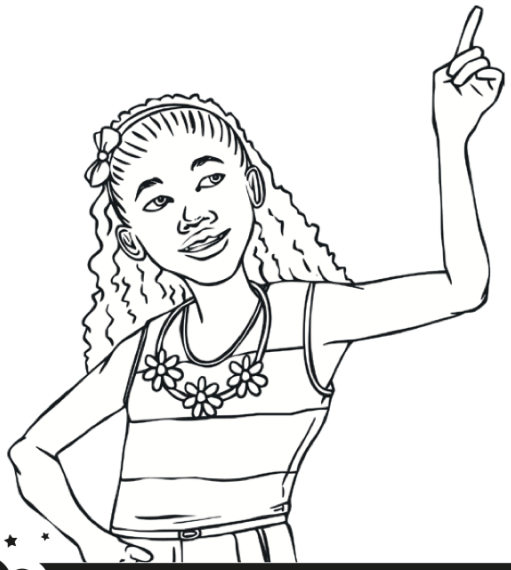

The bus into town takes 35 minutes. If I get on the bus at quarter to 11, what time will I arrive?

Telling the Time in Roman Numerals **Answers**

Question	Answer
1. Write the time shown underneath each clock.	
a.	1 o'clock
b.	half past 5
c.	quarter past 6
d.	quarter to 1
e.	4 o'clock
f.	10 past 11
g.	quarter to 11
h.	8 o'clock
i.	half past 9
2. Use a ruler to draw hands on the clock faces to show these times:	
a.	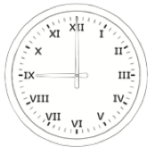 9 o'clock
b.	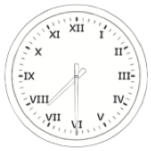 half past 7
c.	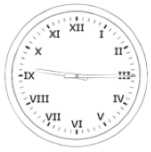 quarter past 9

Question	Answer
d.	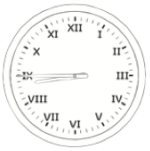 quarter to 9
e.	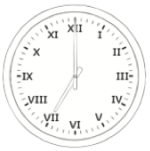 7 o'clock
f.	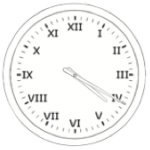 20 past 4
g.	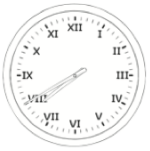 20 to 8
h.	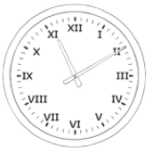 10 past 11
i.	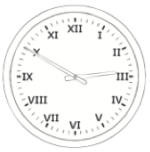 10 to 3
3. Use a ruler to draw hands on the clock faces and write the times underneath to answer the questions.	
a.	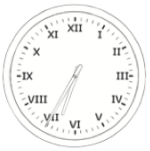 25 to 7
b.	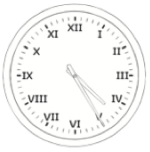 25 past 4
c.	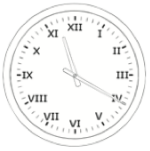 20 past 11